Count the Dots

Write an equation showing the total number of dots in each diagram.

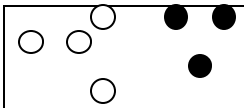	_____ + _____ = _____
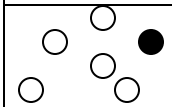	_____ + _____ = _____
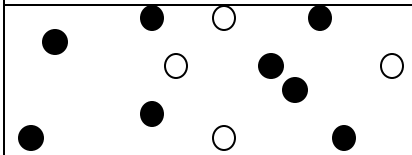	_____ + _____ = _____
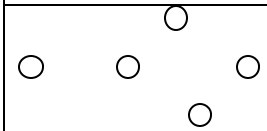	_____ + _____ = _____
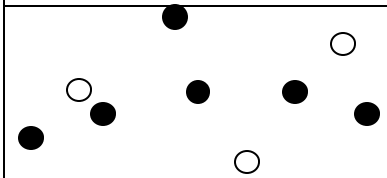	_____ + _____ = _____
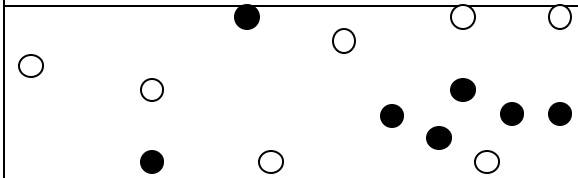	_____ + _____ = _____
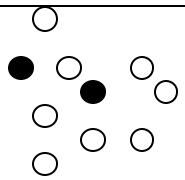	_____ + _____ = _____
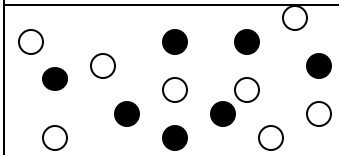	_____ + _____ = _____

©2000 The Innovative Classroom