


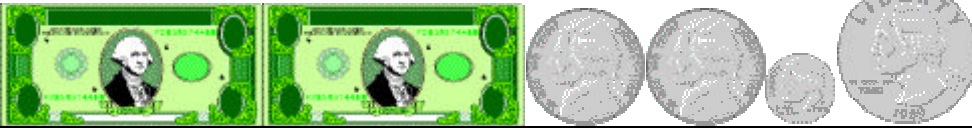








Name _____

Date _____

Count the coins and write the answer in the column to the right	\$ Amount
	
	
	
	
	
	
	
	
	
<p style="text-align: center;">Bonus Problem</p> <p>You spent this money at the store buying candy. If you give the cashier a \$20.00 bill, how much change will you receive?</p> 	<p style="text-align: center;">Change</p>